OG0-021 Q&As

ArchiMate 2 Part 1 Examination

Pass The Open Group OG0-021 Exam with 100% Guarantee

Free Download Real Questions & Answers **PDF** and **VCE** file from:

https://www.lead4pass.com/OG0-021.html

100% Passing Guarantee
100% Money Back Assurance

Following Questions and Answers are all new published by The Open Group Official Exam Center

Instant Download After Purchase
100% Money Back Guarantee
365 Days Free Update
800,000+ Satisfied Customers

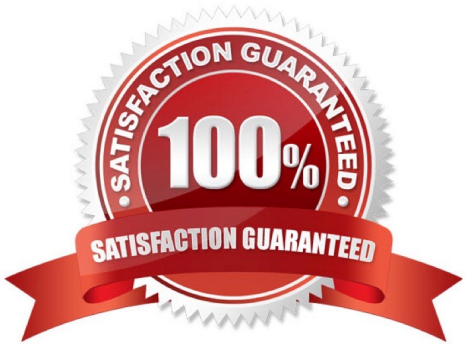

QUESTION 1

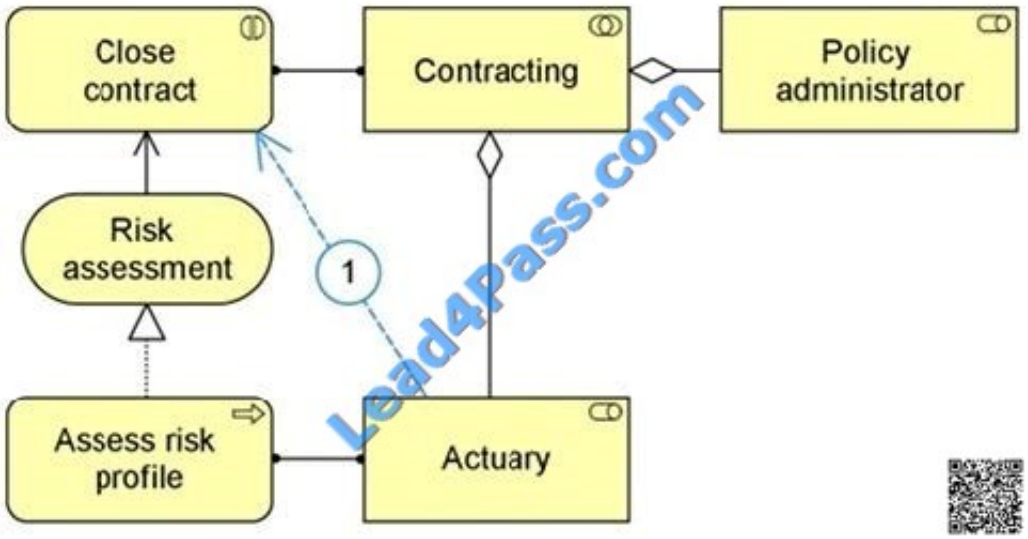

Consider the following diagram:

What is the strongest structural relationship that can be derived from business role Actuary to business interaction Close contract (indicated by number 1 in the diagram)?

A. Assignment

B. Aggregation

C. Realization

D. Used by

Correct Answer: D

QUESTION 2

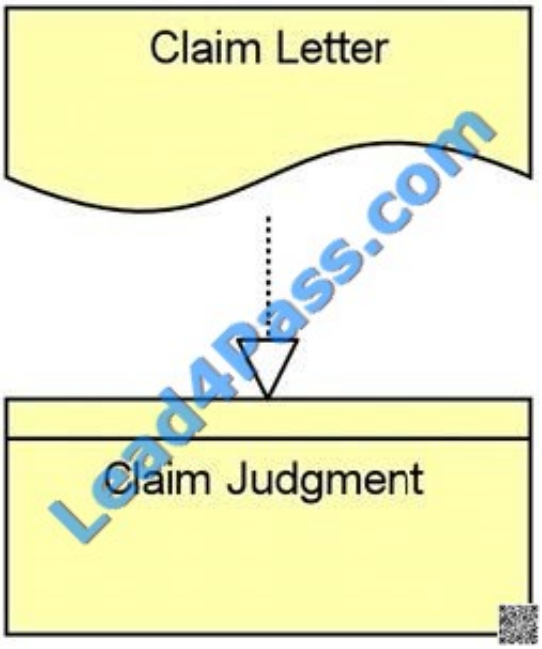

Consider the following diagram:

Which of the following most correctly interprets the diagram?

A. A Claim Letter represents a Claim Judgment

B. Information from Claim Letters is considered in Claim Judgments

C. Claim Letters are written before Claim Judgments are made

D. A Claim Letter is a particular type of Claim Judgment

Correct Answer: A

QUESTION 3

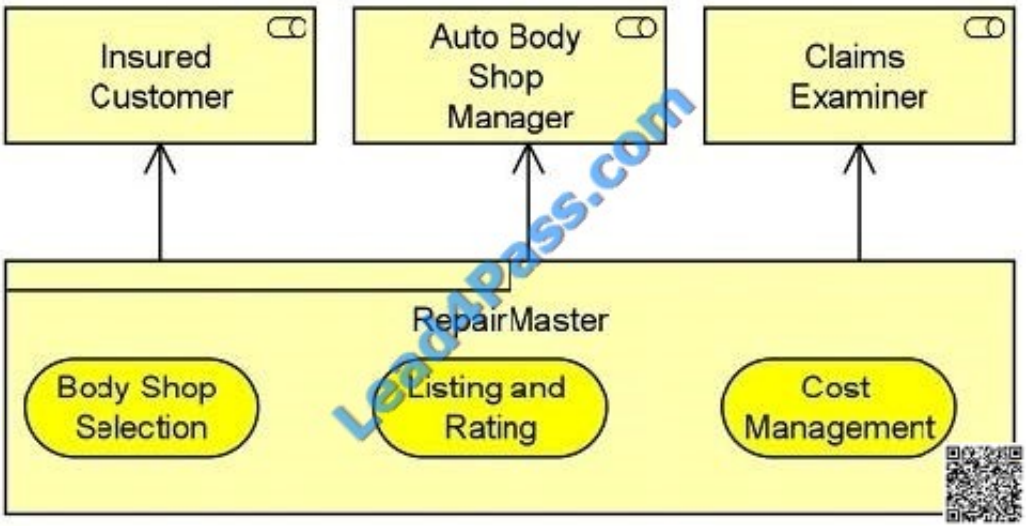

The PRO-FIT division of ArchiSurance has a new offering that is described by the following diagram:

Which of the following statements most accurately interprets this diagram?

A. RepairMaster is a business product that includes three services and is used by three different roles

B. RepairMaster is a business service that includes three products and is used by three different business actors

C. RepairMaster is a business object that holds information about three different services, and is accessed by three different roles

D. RepairMaster is a business product that delivers three different kinds of value to the three different roles that use it

Correct Answer: A

QUESTION 4

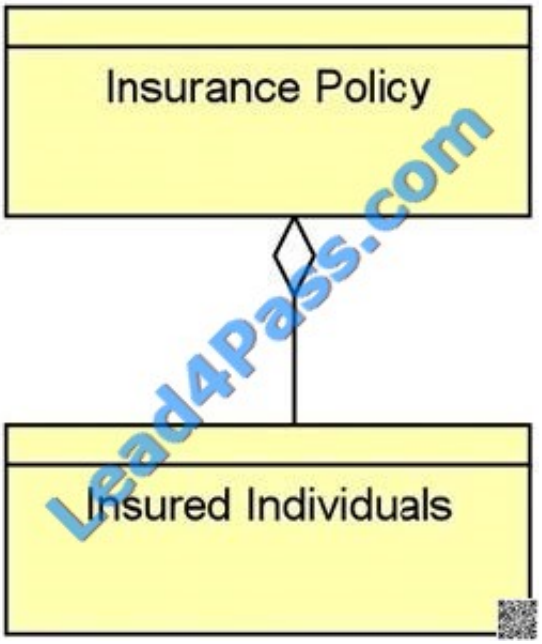

Consider the following diagram, which shows a relationship between two business objects: Which of the following best describes the relationship shown in the diagram between Insurance Policy and Insured Individuals?

A. Insurance policy is composed of insured individuals

B. Insurance policy is used by insured individuals

C. All required information about insured individuals is stored within the insurance policy record

D. Insurance policy groups insured individuals

Correct Answer: D

QUESTION 5

Which standard ArchiMate viewpoint focuses on the organization of a company, department or other group of people

and locations?

A. Actor Co-operation viewpoint

B. Business Function viewpoint

C. Organization viewpoint

D. Social Map viewpoint

Correct Answer: C

OG0-021 PDF Dumps OG0-021 VCE Dumps OG0-021 Study Guide

To Read the Whole Q&As, please purchase the Complete Version from Our website.

Try our product !

100% Guaranteed Success
100% Money Back Guarantee
365 Days Free Update
Instant Download After Purchase
24x7 Customer Support
Average 99.9% Success Rate
More than 800,000 Satisfied Customers Worldwide
Multi-Platform capabilities - Windows, Mac, Android, iPhone, iPod, iPad, Kindle

We provide exam PDF and VCE of Cisco, Microsoft, IBM, CompTIA, Oracle and other IT Certifications.
You can view Vendor list of All Certification Exams offered:

https://www.lead4pass.com/allproducts

Need Help

Please provide as much detail as possible so we can best assist you.
To update a previously submitted ticket:

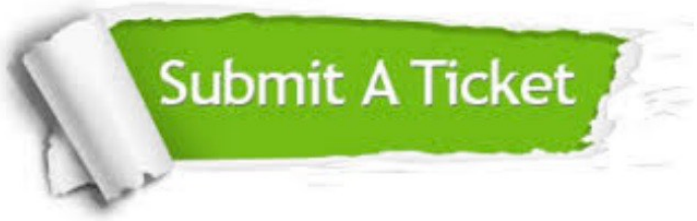

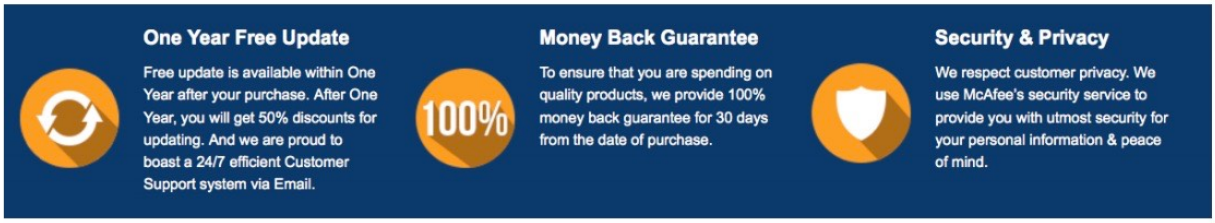

Any charges made through this site will appear as Global Simulators Limited.
All trademarks are the property of their respective owners.
Copyright © lead4pass, All Rights Reserved.